Fraction worksheets on basic concepts

www.fractionsworksheets.ca

Write a fraction for the shaded part of each shape: **(First two are done as an example)**

1.

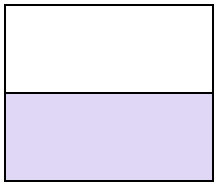

$= \frac{1}{2}$

2.

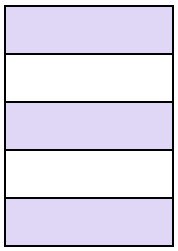

$= \frac{3}{5}$

3.

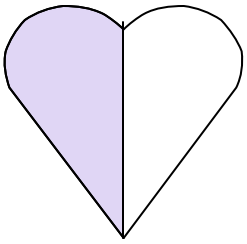

=

4.

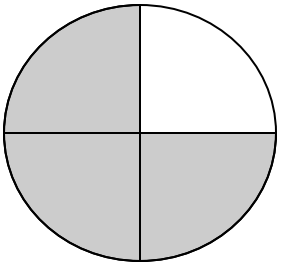

=

5.

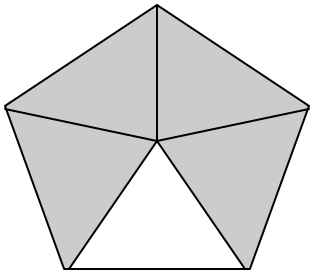

=

6.

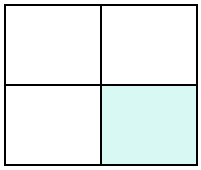

=

7.

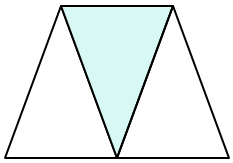

=

8.

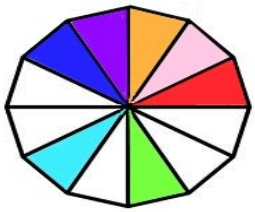

=

9.

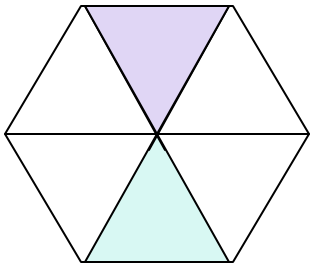

=

10.

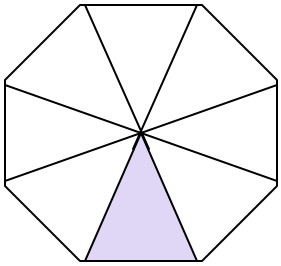

=